Beregn areal af parallelogrammer (3)

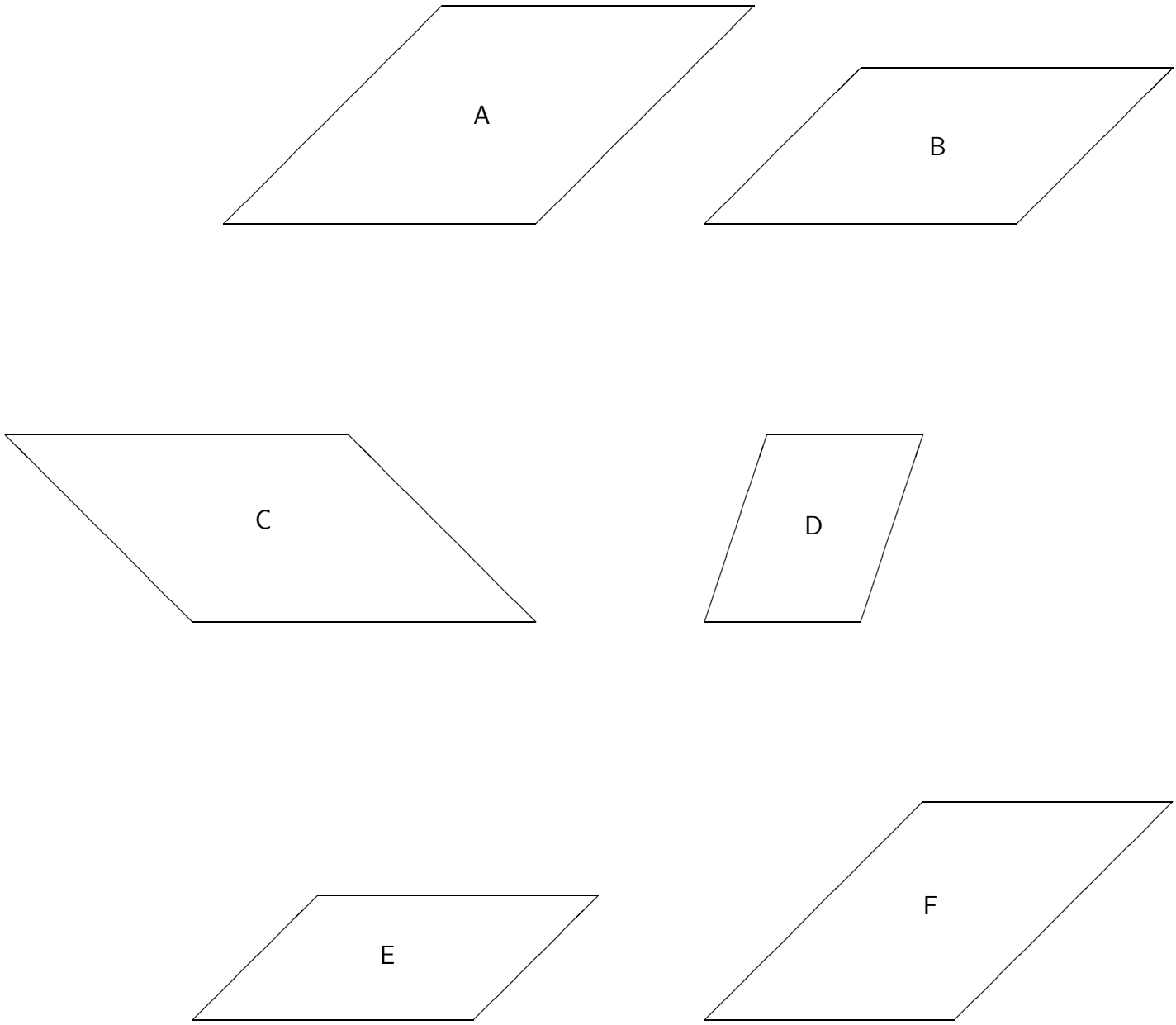

Mål figuren og beregn arealet

	A	B	C	D	E	F
Grundlinje						
Højde						
Areal i cm^2						

Copyright © 2004 www.matematikbogen.dk