Beregn areal og omkreds af rektangler (3)

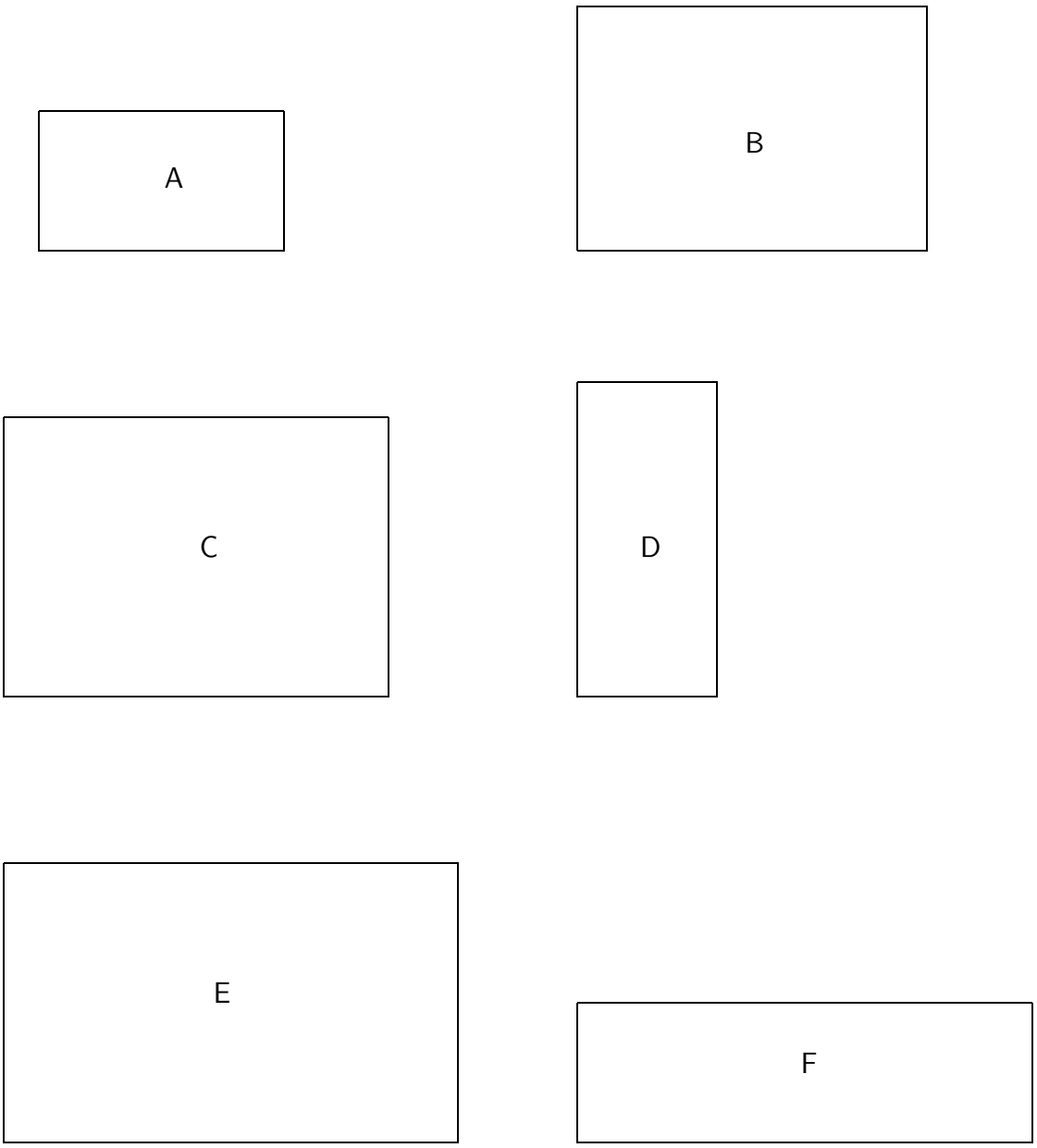

Mål figuren og beregn areal og omkreds

	A	B	C	D	E	F
Grundlinje						
Højde						
Areal i cm^2						
Omkreds i cm						

Copyright © 2004 www.matematikbogen.dk